<u>Worksheet</u>: Identify the symmetry transformations for the shapes shown below that preserve the patterns

1.

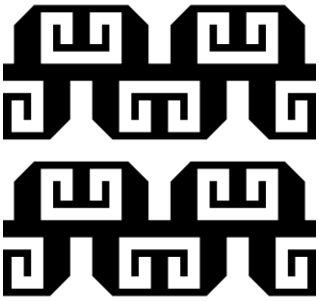

2.

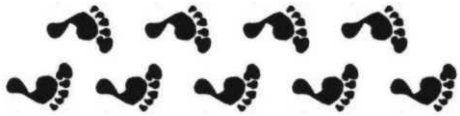

3.

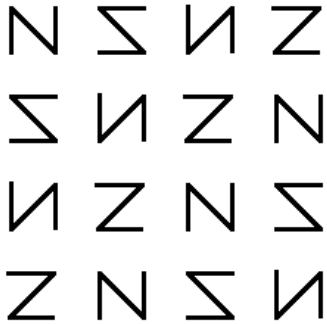

4.

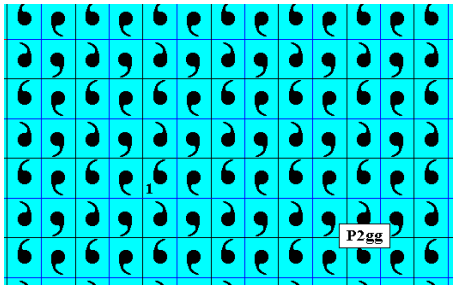

5.

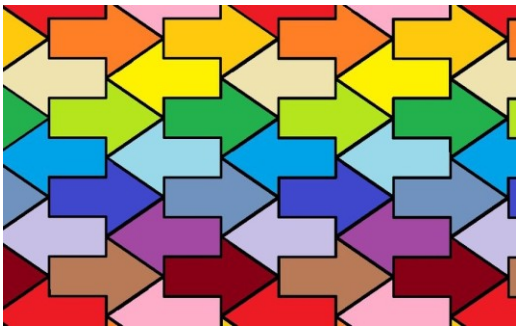

6. Find all alphabets in the English language with

a. Reflection Symmetry and identify the axis of reflection.
b. Rotational Symmetry and identify the angle of reflection.